Lundi 22 février 2021

1 Relie les nombres à leur place sur la droite graduée

68 88 84 99 96

60 70 80 90 100

2

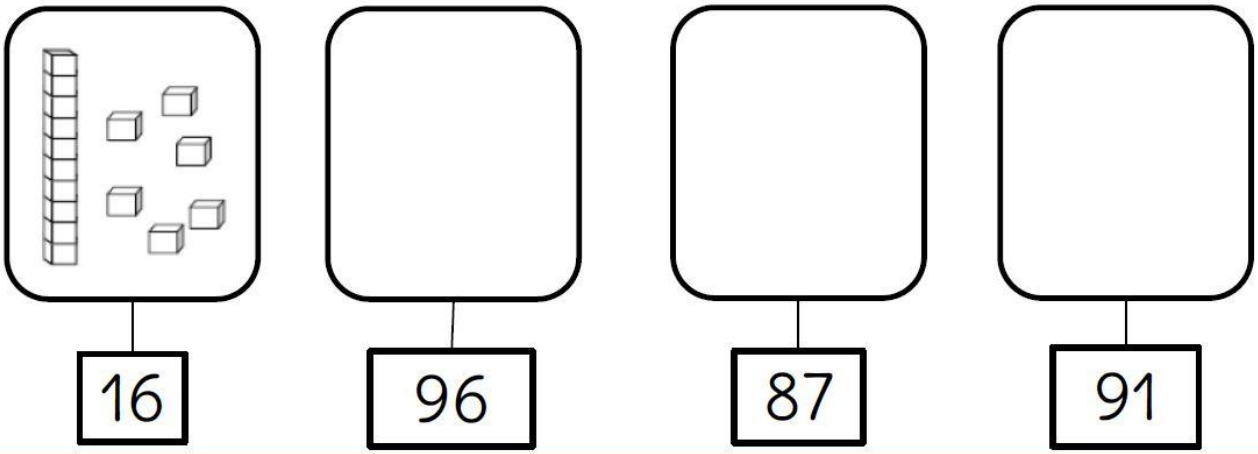

Dessine le nombre en barres

Ecris les nombres en lettre.

1 : .....

5 : .....

12 : .....

7 : .....

14 : .....

20 : .....

1 Aide-toi des étiquettes pour écrire les nombres

89	
94	
92	

quatre

neuf

douze

vingt

quatorze

Complète avec le bon nombre :

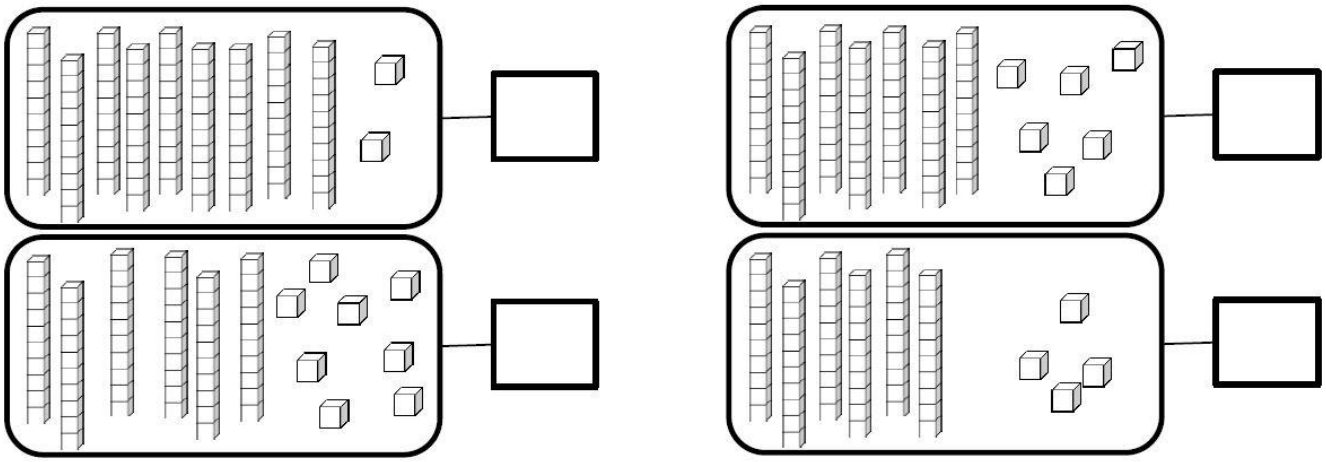

Complète la bande numérique:

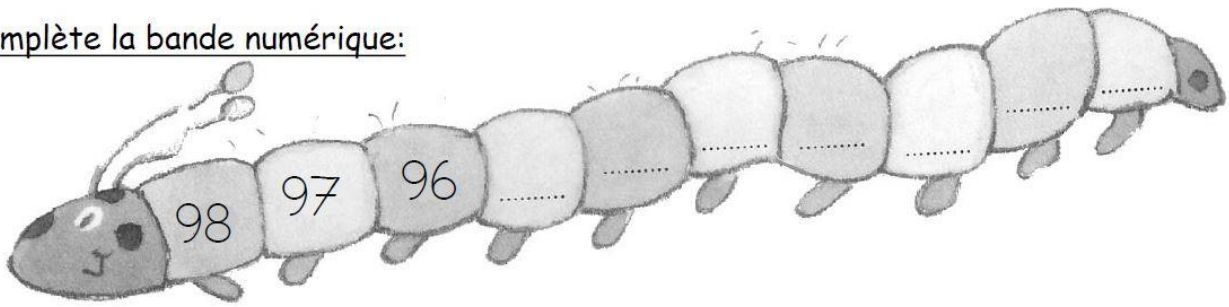

Lundi 22 février 2021

1 Relie les nombres à leur place sur la droite graduée

29 38 34 51 45

20 30 40 50

2

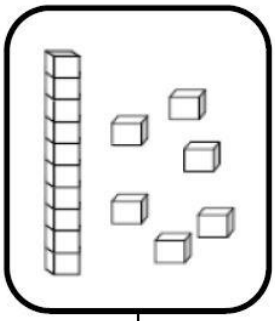

Dessine le nombre en barres

16 46 44 31

3 Aide-toi des étiquettes pour écrire les nombres

46	
38	
42	

deux

six

huit

trente

quarante

Complète avec le bon nombre :

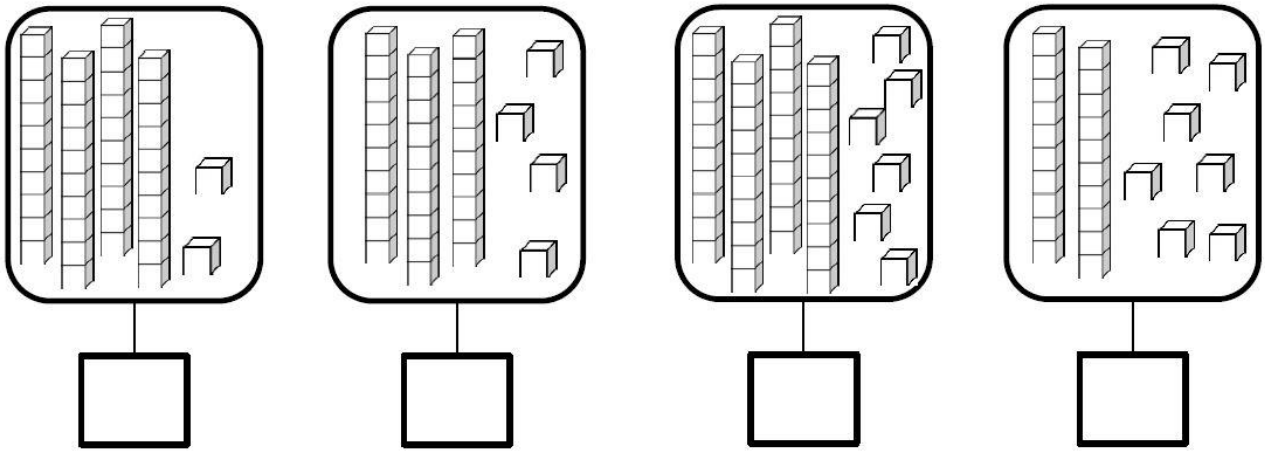

Complète la bande numérique:

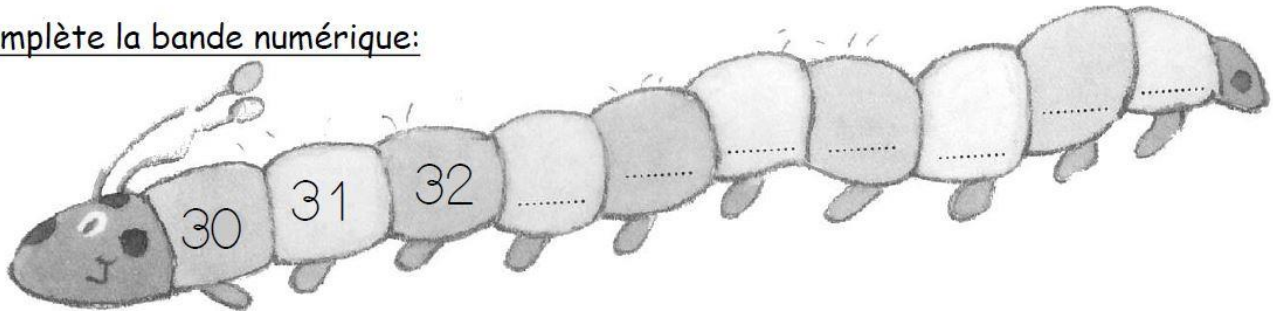

Compte en faisant des paquets de 10

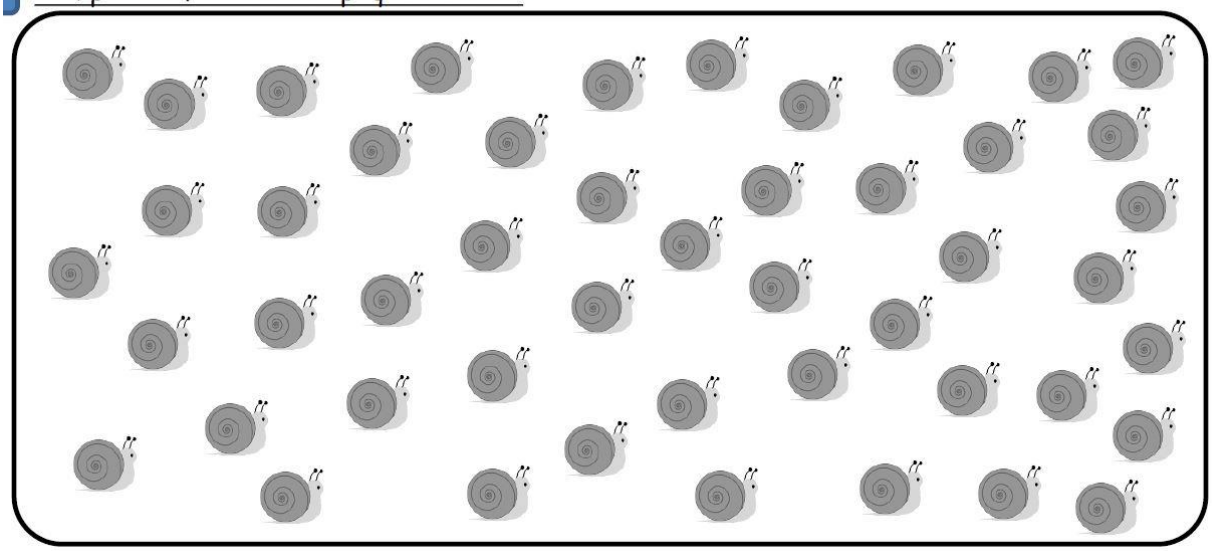

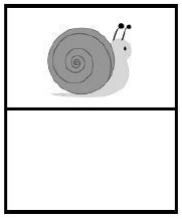

Lundi 22 février 2021

1 Ecris les nombres sur la droite graduée :

0 10 20

2 Dessine des ronds

15 12 14 13

1 Complète avec le bon nombre :

2

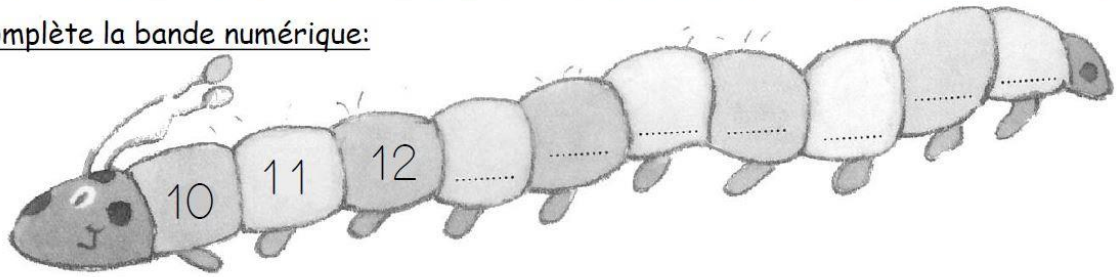

Complète la bande numérique:

Mardi 23 février 2021

Trace les segments demandés .

A

B

C

D

E

F

A 7 cm	**C** 12 cm	**E** 16 cm
B 3 cm	**D** 9 cm	**F** 14 cm

1 Colorie les bandes selon la longueur demandée.

15 cm

4 cm

13 cm

8 cm

11 cm

10 cm

2 Indique la longueur de chaque segment .

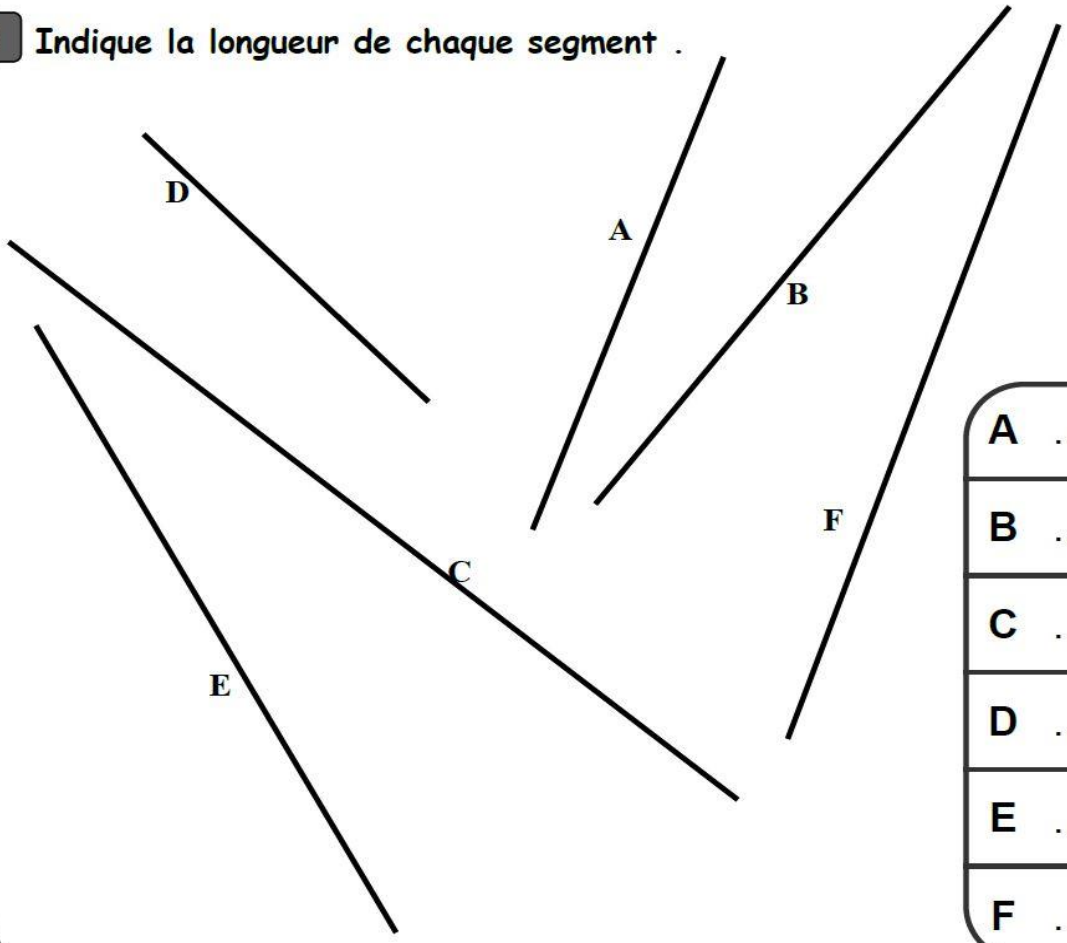

A	…… cm
B	…… cm
C	…… cm
D	…… cm
E	…… cm
F	…… cm

Mercredi 24 février 2021

1

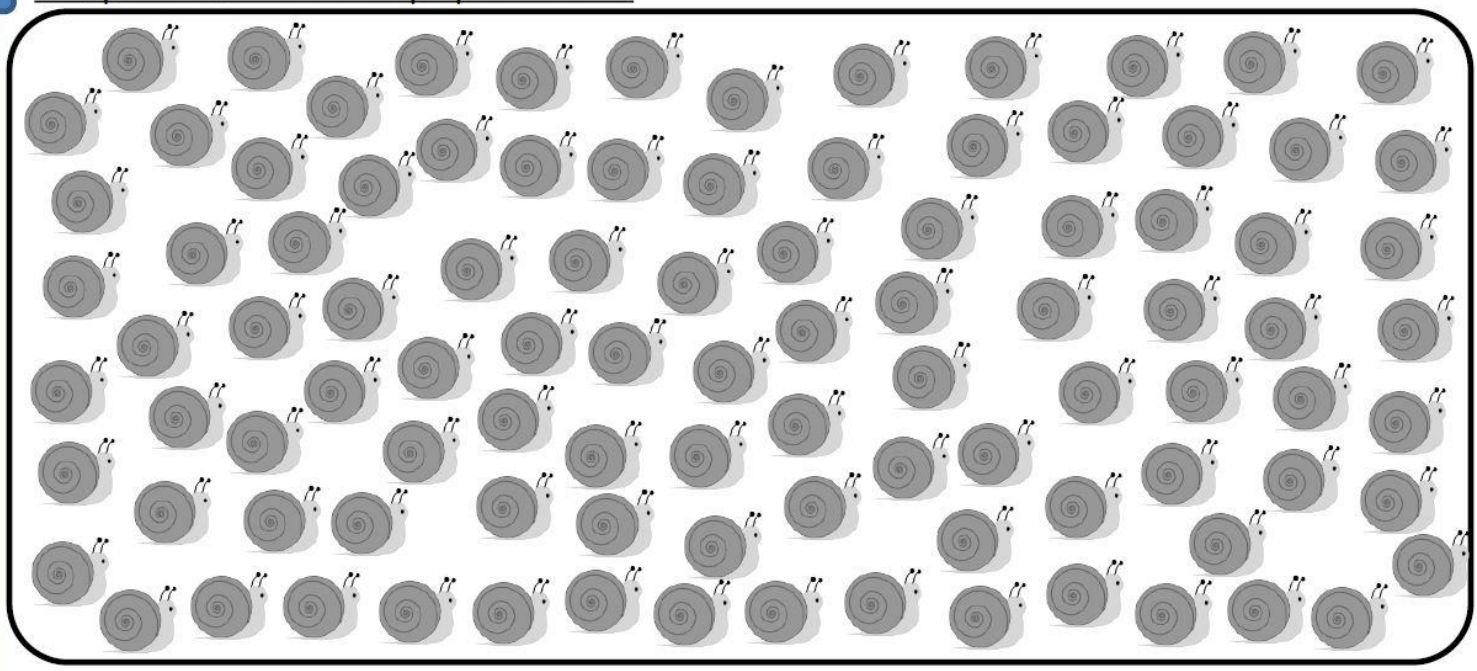

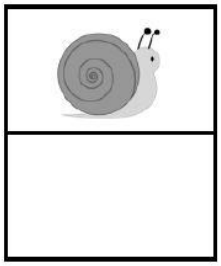

Compte en faisant des paquets de 10

Ecris les nombres dans l'ordre décroissant, du plus grand au plus petit:

79 - 89 - 75 - 44 - 54 - 79

Mercredi 24 février 2021

Compte en faisant des paquets de 10

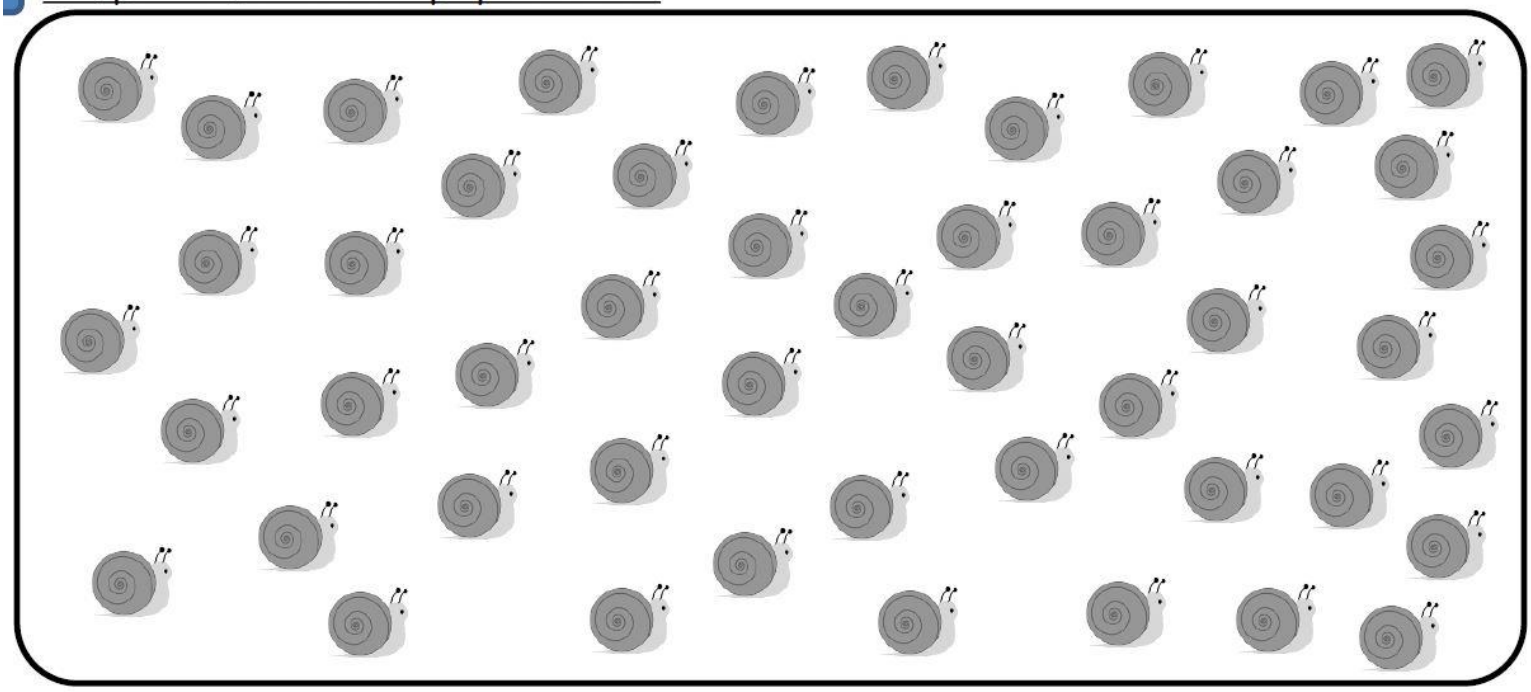

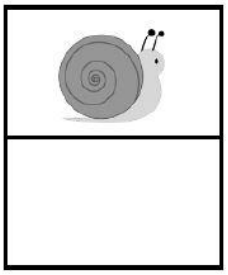

Ecris les nombres dans l'ordre décroissant, du plus grand au plus petit:

42 - 23 - 34

7 - 47 - 17

Όνομα:

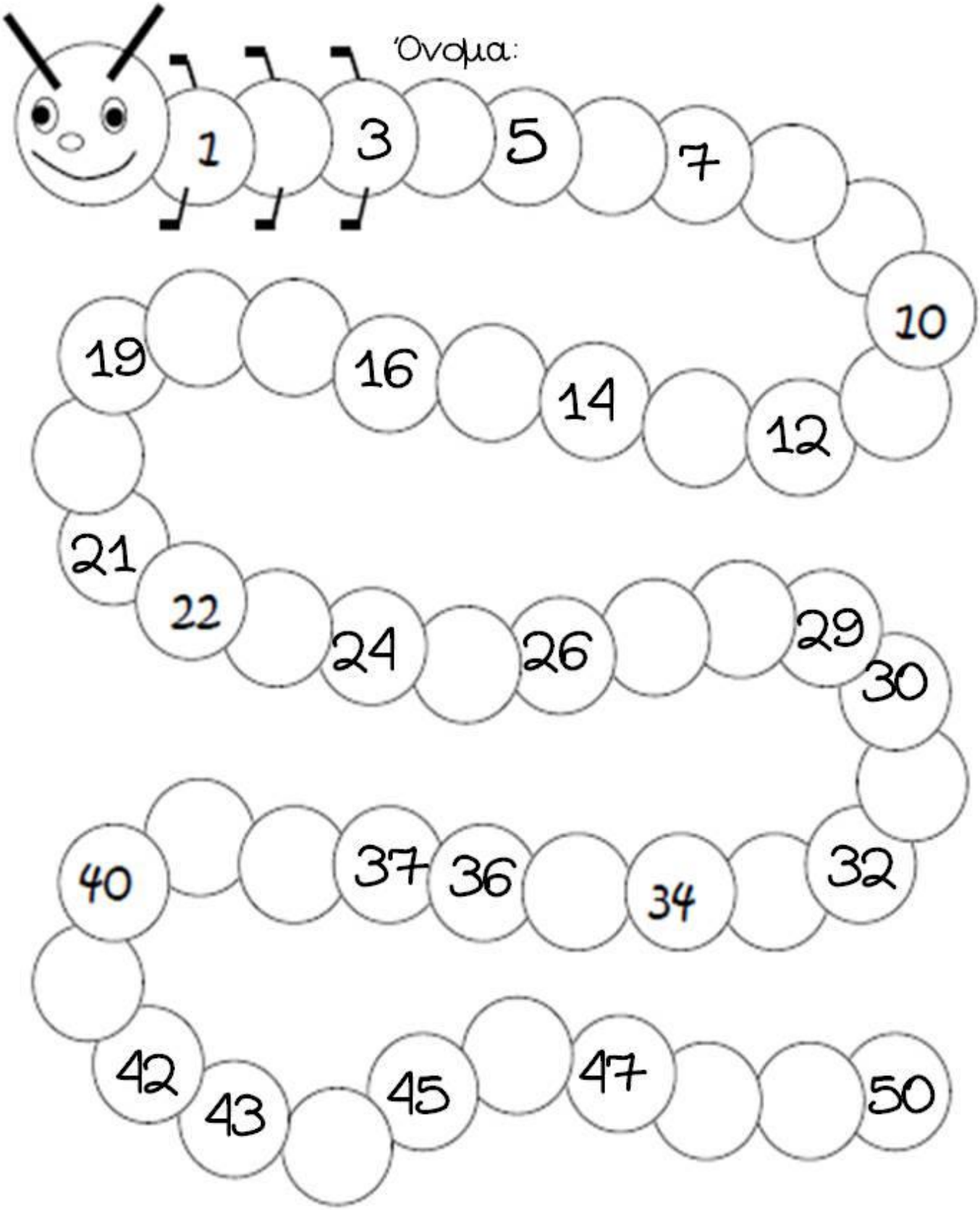

Mercredi 24 février 202

1

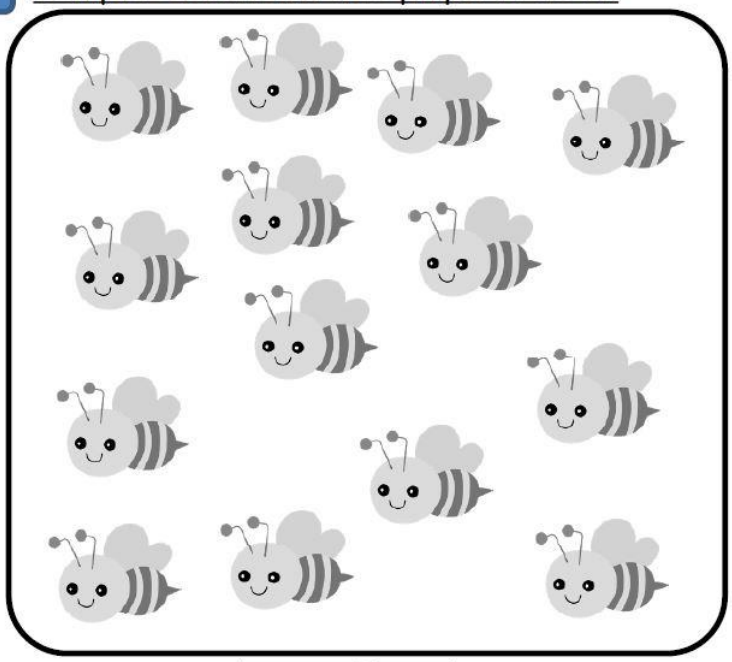

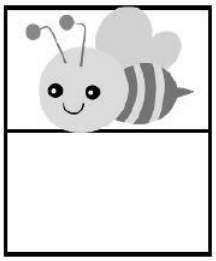

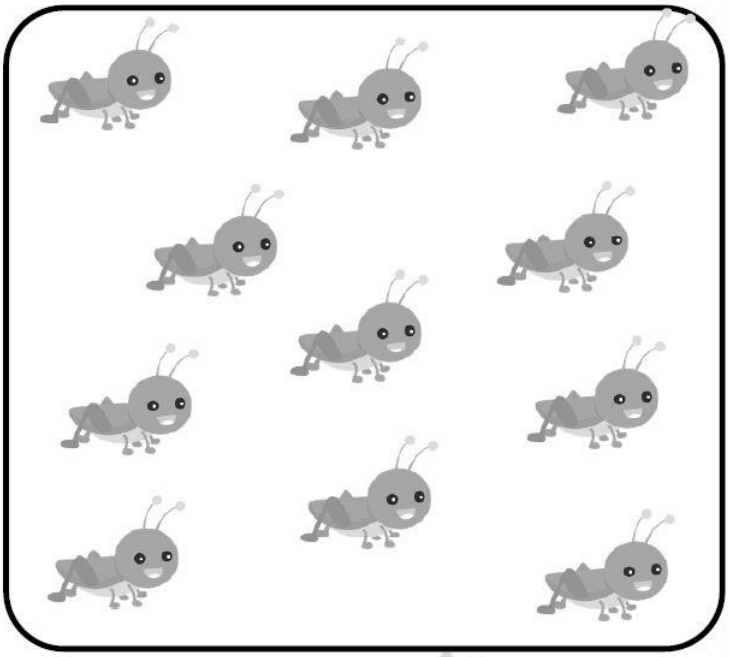

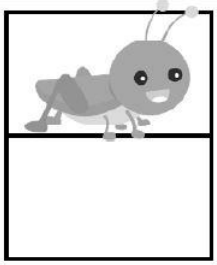

Compte en faisant des paquets de 10

2 Ecris les nombres dans l'ordre croissant, du plus petit au plus grand:

8 - 14 - 6

7 - 16 - 14

Jeudi 25 février 2021

Observe ces polygones. Puis fais les exercices.

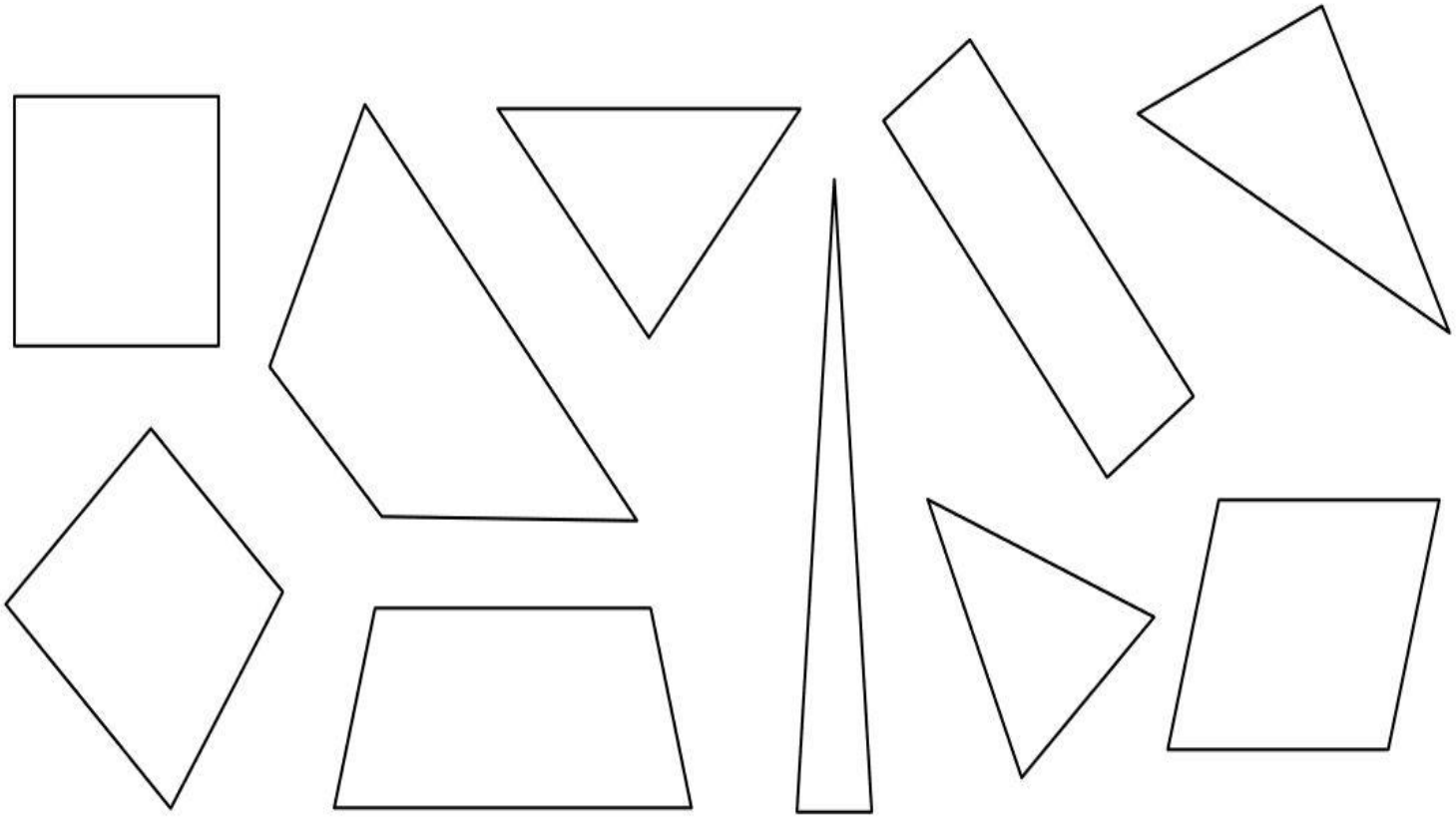

www.lutinbazar.fr

1 Colorie seulement les triangles.

❷ **Reproduis ces triangles.**

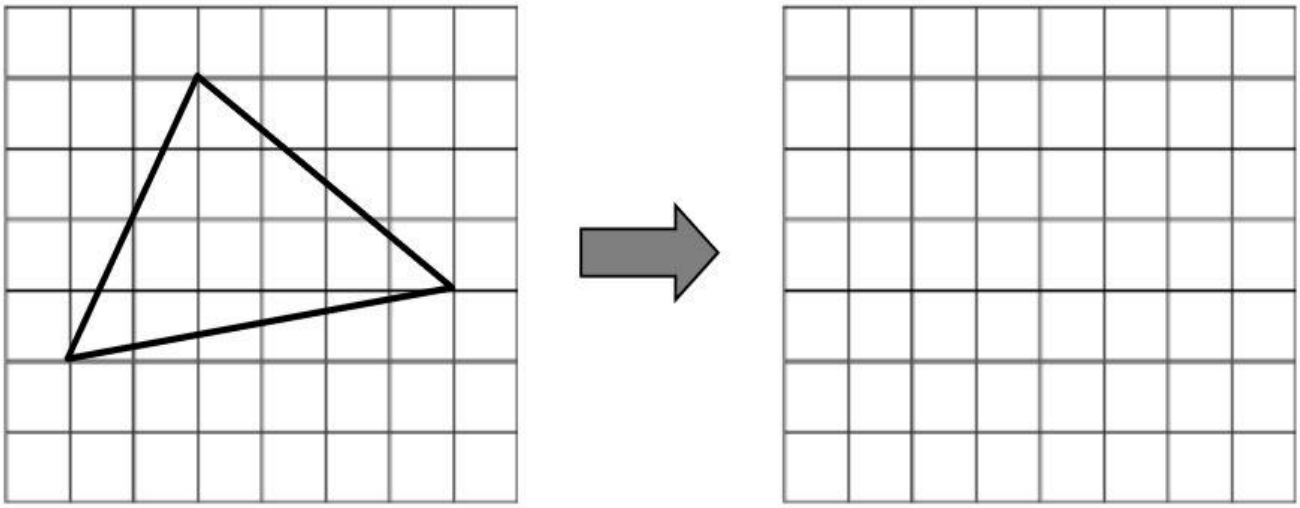

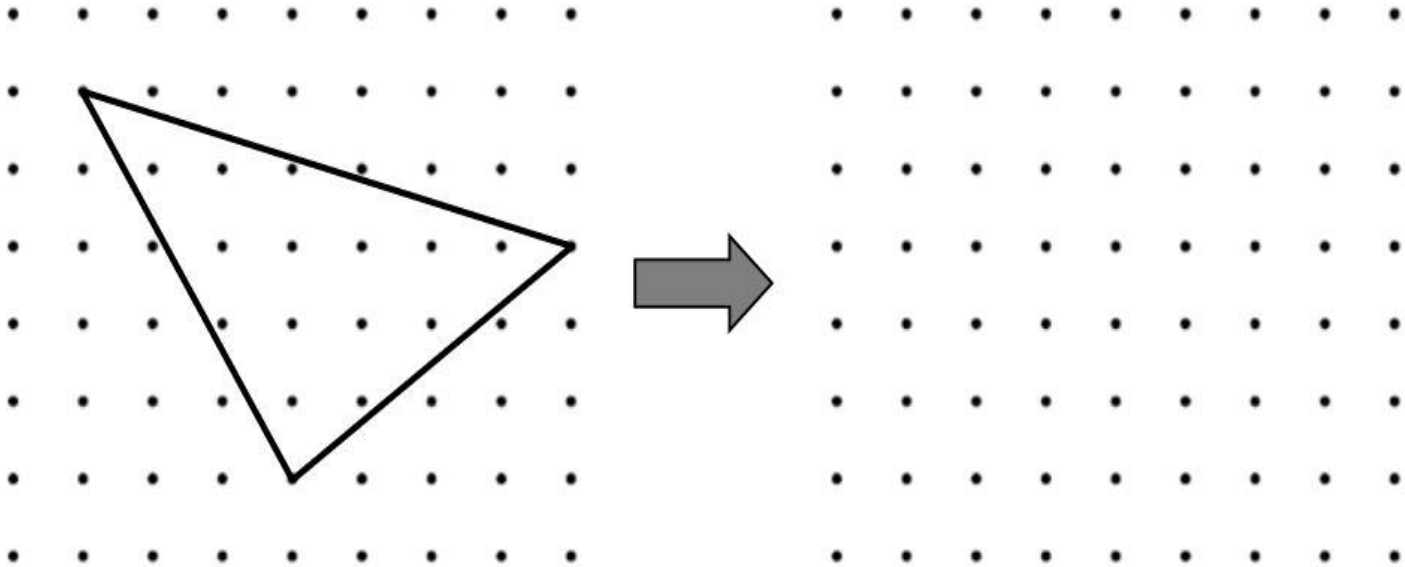

❶ Reproduis le personnage sur le quadrillage de droite.

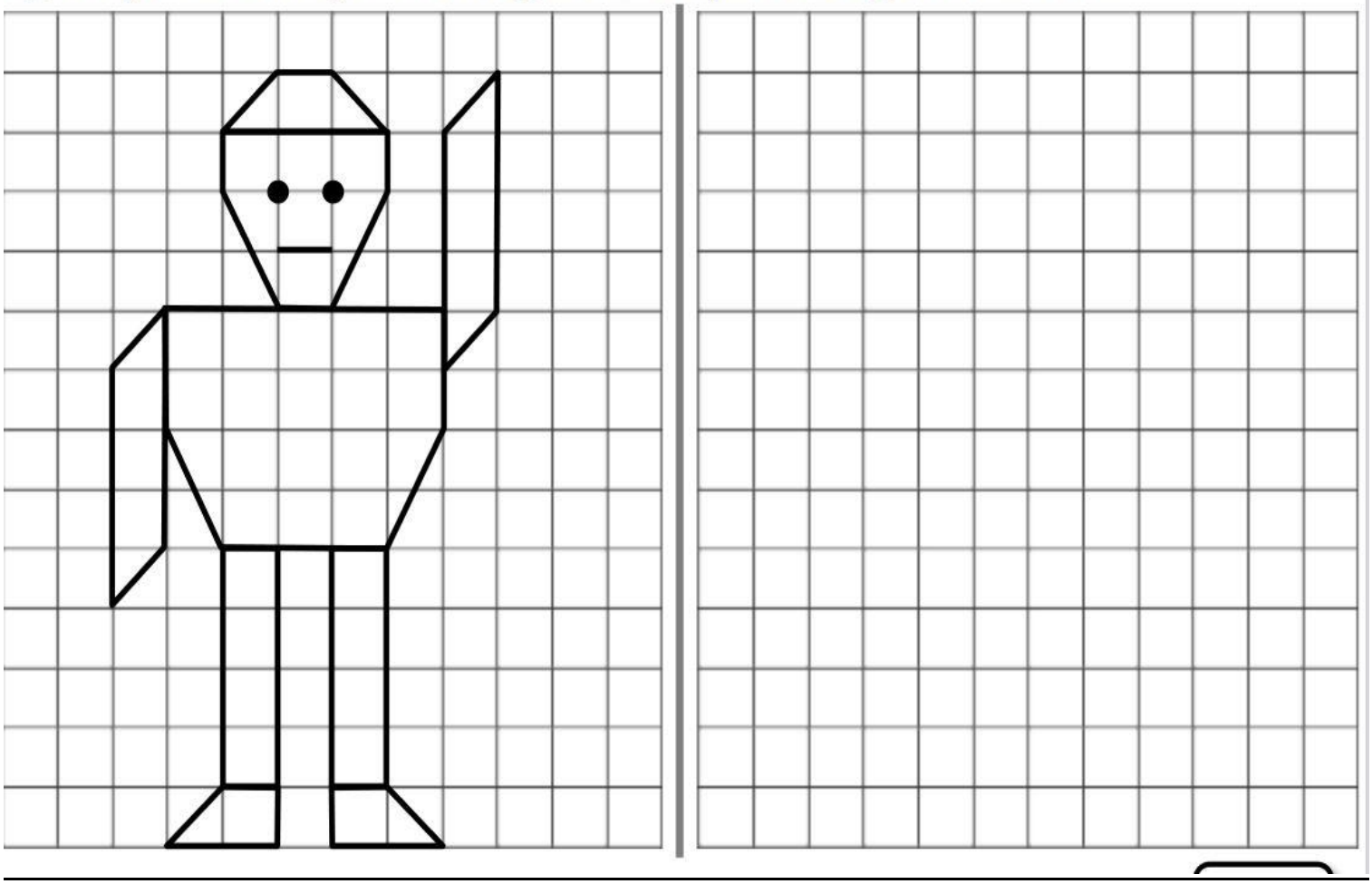

Vendredi 26 février 2021

EXERCICE 1 : Résous les additions posées

	d	u
	3	8
+	2	1
	…	…

38 + 21 = ……

	d	u
	2	2
+	1	4
	…	…

22 + 14 = ……

	d	u
	5	3
+	3	1
	…	…

53 + 31 = ……

	d	u
	1	7
+	6	2
	…	…

17 + 62 = ……

EXERCICE 2 : Pose les additions

http://ritamoutarde.eklablog.com

	d	u
	…	…
+	…	…
	…	…

7 + 12 = ……

	d	u
	…	…
+	…	…
	…	…

25 + 20 = ……

	d	u
	…	…
+	…	…
	…	…

42 + 16 = ……

	d	u
	…	…
+	…	…
	…	…

27 + 2 = ……

	d	u
	…	…
+	…	…
	…	…

50 + 20 = ……

	d	u
	…	…
+	…	…
	…	…

8 + 81 = ……

	d	u
	…	…
+	…	…
	…	…

34 + 12 = ……

	d	u
	…	…
+	…	…
	…	…

11 + 56 = ……

Vendredi 26 février 2021

Calcule les opérations suivantes

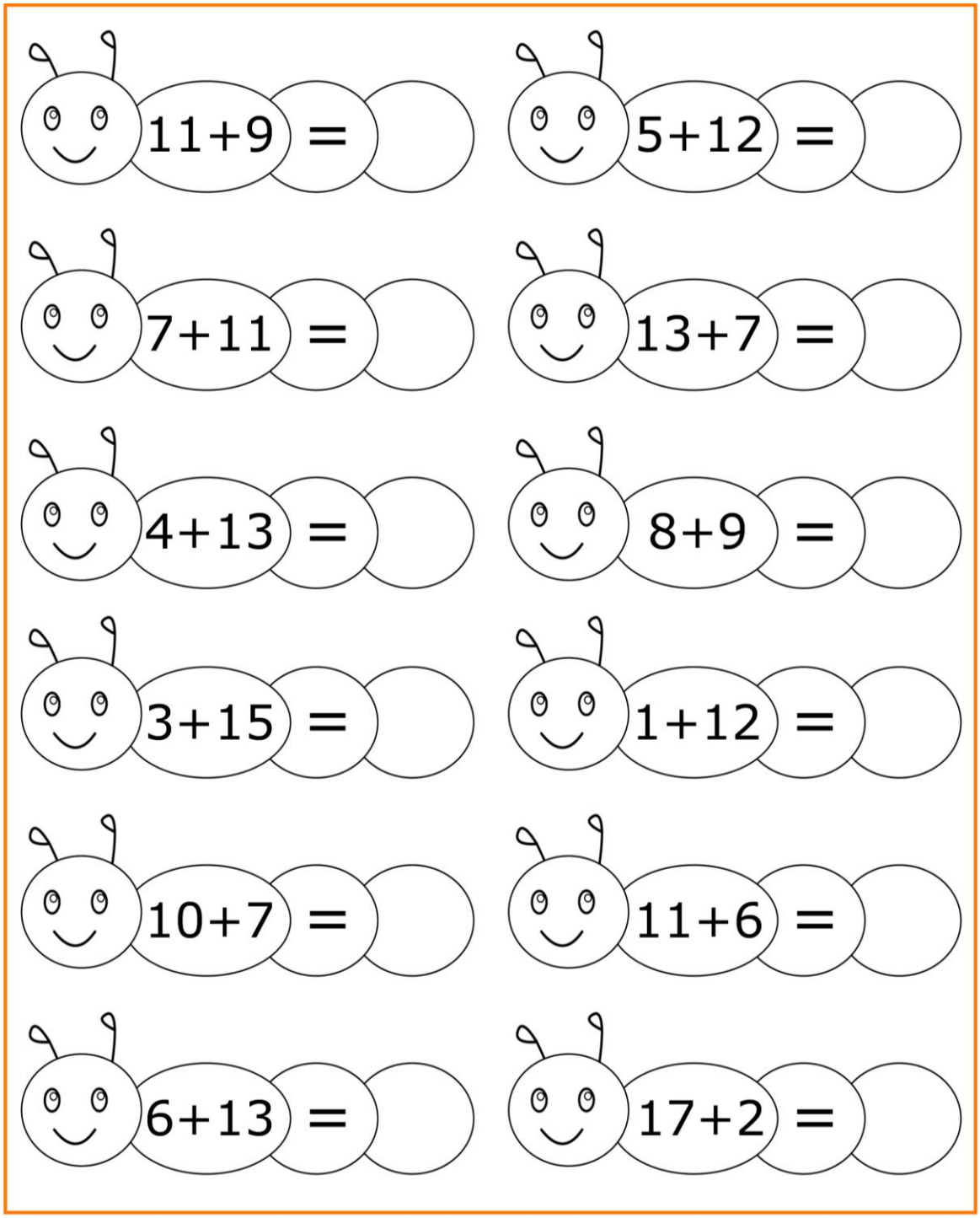